Practice tests only-not for offical use

COPYRIGHT 2018 TMTA/TMTEF

TMTA★SA
Texas Music Teachers Association
★Student Affiliate★

Whitlock Level 12
Spring 2019

Name_____
Last Name, First Name. Please print clearly or affix label.

ALPHA CODE School Grade_____Date_____

Notice: Do NOT make any extra marks or comments on the test. Points may be deducted.

Points

1.

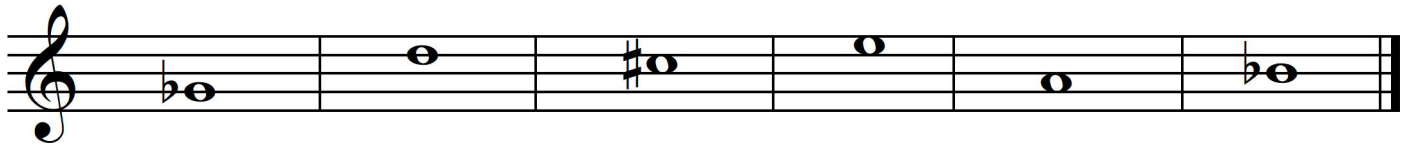

On the staff below, write the indicated **triads** in root position. Use whole notes. 6
The given note is the fifth of the triad. ***Do not change the given note.***

dim min AUG MAJ AUG min

2. Spell the triads with the given roots. Use appropriate upper case and lower case letters. 4

	Major	Augmented	minor	diminished
A♭	____ - ____	____ - ____ - ____	____ - ____ - ____	____ - ____ - ____
C#	____ - ____	____ - ____ - ____	____ - ____ - ____	____ - ____ - ____

3.

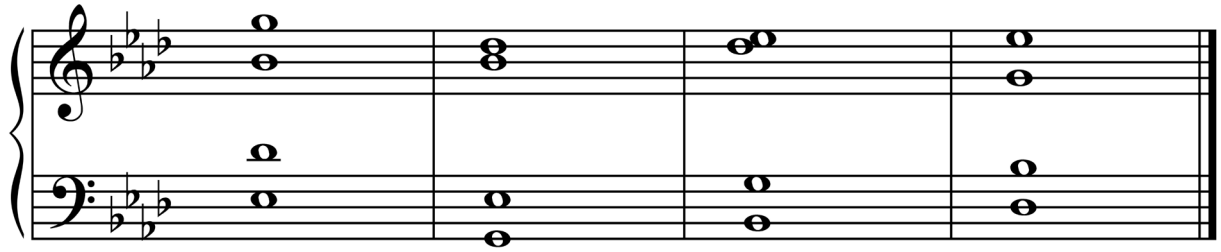

Resolve each V^7 chord to its tonic. Use whole notes and proper voice leading. 4

A♭ Major V^7 I V^6_5 I V^4_3 I V^2 I^6

4.

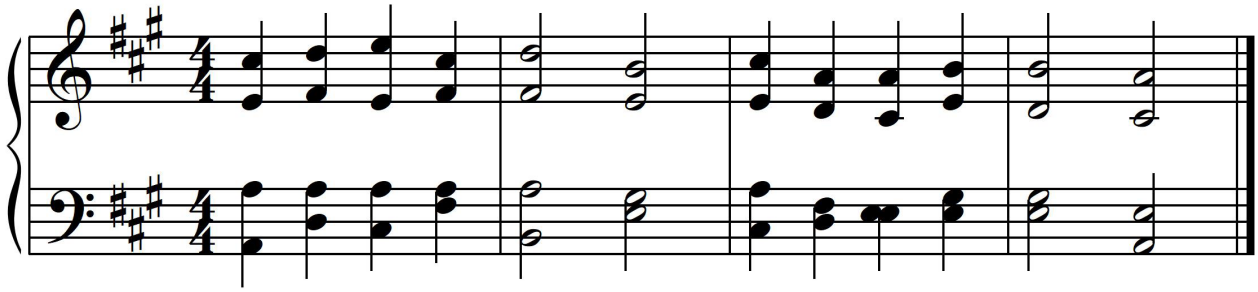

For the following four-part harmonic example:
A. Identify the key signature on the line above the staff. 1
B. Write a Roman numeral below each chord with figured bass numbers (Arabic superscripts) as needed. Included may be: All primary chords **I**, **IV**, **V**, V^7 (in root position or inversions), and the **ii**, ii^6, ii^7, **iii**, **vi** and vi^6. 6

Key of _____

___ ___ ___ ___ ___ ___ ___ ___ ___ ___ ___ ___

Practice tests only-not for offical use

5.

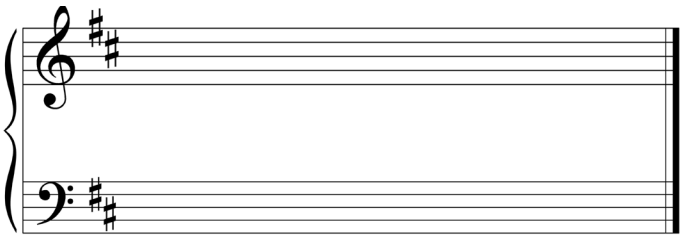

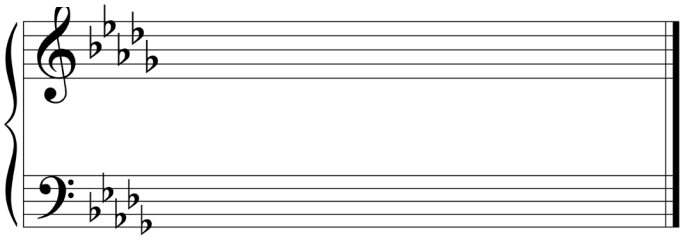

For the following examples:

A. Identify the **Major** or **harmonic minor keys** on the lines above the staff. 1

B. Using close position four-part harmony, write the **indicated chord progressions**. ***Use whole notes.*** 2.5

Roots **must** be in the bass voice **unless otherwise indicated.** 2.5

Use proper voice leading. 2

Key of _____

I IV I^6_4 V^7 I

Key of _____

i iv i^6_4 V i

6. On the staves below:

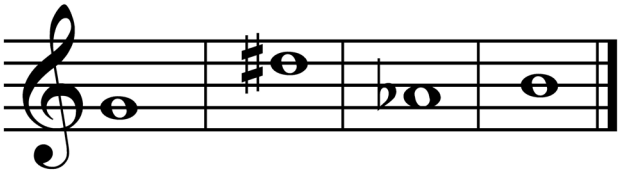

A. Construct the indicated interval **above** each given note. ***Do not change the given note.*** 2

Type:	min	PER	MAJ	AUG
Size:	3rd	4th	3rd	5th

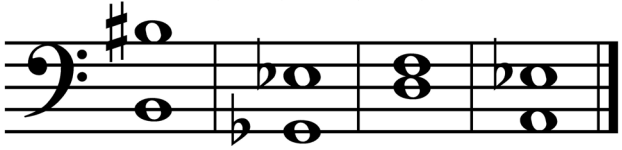

B. Classify each of these intervals by **type and size.** Example: MAJ 7th. 2

Choose MAJ, min, PER, dim, or AUG.

Type:	_____	_____	_____	_____
Size:	_____	_____	_____	_____

7. The names of two **Major** keys are given below. For each **Major** key:

A. Draw the Major **key signature** in the first measure. 1

B. Above the second measure, name the **parallel minor key.** 1

C. Draw the **parallel minor key signature** in the second measure. 1

D. Name the **relative minor key** in the blank above the third measure. 1

E. Draw the **relative minor key signature** in the third measure. 1

A Major ____ **parallel minor** ____ **relative minor**

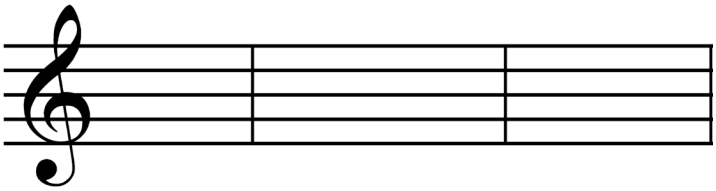

B♭ Major ____ **parallel minor** ____ **relative minor**

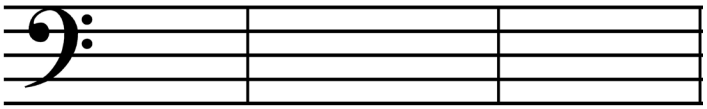

Practice tests only-not for offical use

Name_____

Last Name, First Name. Please print.

8.

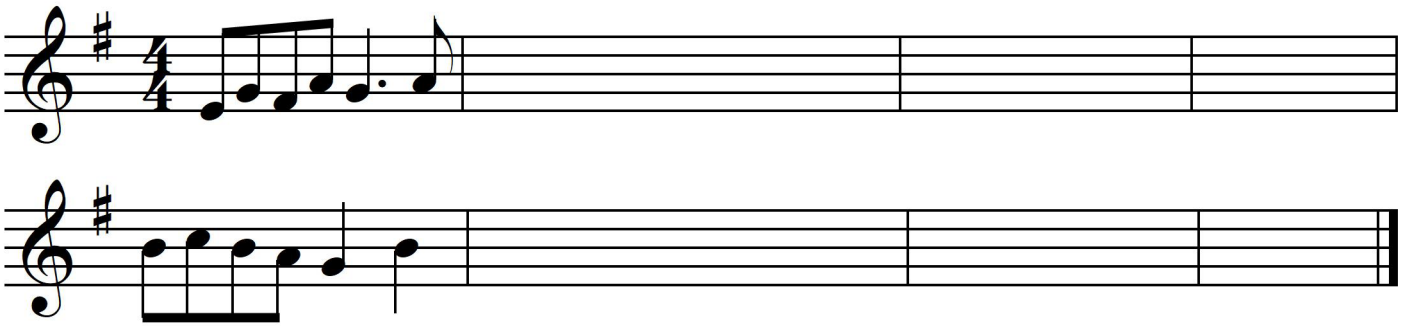

Complete this eight-measure melody in the indicated **melodic minor** key.

A. In measure two, write a **melodic sequence or rhythmic imitation** of measure one. [2]

B. End the first phrase on **a note of the dominant chord**. [2]

C. End the second phrase on the **tonic.** [1]

D. Both phrases must end on a **strong beat.** [1]

E. The melody **must demonstrate** correct use of the **melodic form** of the minor scale**, ascending and descending.** [2]

[4]

e minor, melodic form

9.

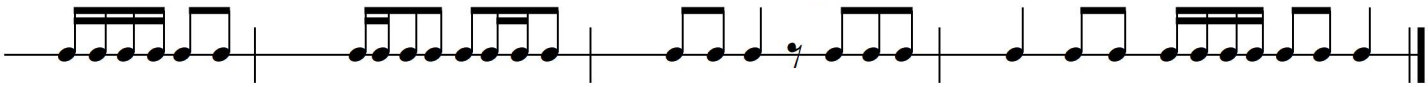

Each measure is characteristic of the use of a particular meter:

A. Write the correct time signature at the beginning of each measure. Use **four** of these time signatures **once**: [4]

$\frac{2}{4}$ $\frac{3}{2}$ $\frac{4}{4}$ $\frac{5}{4}$ $\frac{6}{8}$ $\frac{9}{8}$

B. Below each measure specify if the meter is simple, compound, or asymmetrical. [2]

_____ Meter _____ Meter _____ Meter _____ Meter

10.

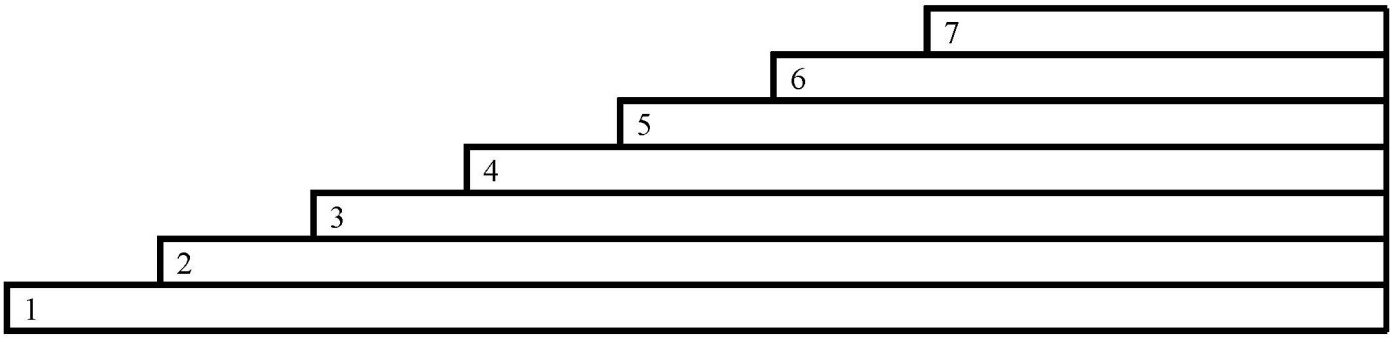

On the diagram below, write the names of the scale degrees in a major or harmonic minor key in the space beside the correct number. [7]

Practice tests only-not for offical use

11. The **Sonata-Allegro Form** consists of three principal parts:

I. _____ II. _____ III. _____ 3

Parts I and III are divided into two parts: A. _____ Theme B. _____ Theme 1

Using the divisions listed above, analyze the first movement of: Beethoven Sonata Op. 49, No. 2.

I A begins at measure _____ and is in the key of _____.	1
I B begins at measure _____ and is in the key of _____.	1
II begins at measure _____.	1
III A begins at measure _____ and is in the key of _____.	1
III B begins at measure _____ and is in the key of _____.	1

12. Write the number of the correct definition in the blank. 10

_____ Ballet
_____ Alberti bass
_____ Rondo form
_____ Invention
_____ *troppo*
_____ Oratorio
_____ counterpoint
_____ *senza*
_____ dominant seventh chord
_____ open harmony

1. A seventh chord built on the dominant
2. A sacred theatrical drama that is sung, but performed without action, costumes or scenery
3. A theatrical dance
4. A composition in which the first theme returns repeatedly. (A-B-A-C-A-etc.)
5. Too much
6. The use of two or more melodic lines
7. Without
8. A bass line made up of broken chords
9. A short piece with two-voice or three-voice contrapuntal texture
10. Four-part harmony with an octave or more between the soprano and tenor voices

Practice tests only-not for offical use

Name_____

Last Name, First Name. **Please print.**

13. The following musical excerpts are examples of different types of **texture** in music. Label each example as **monophonic, homophonic, or polyphonic.** 3

A. _____

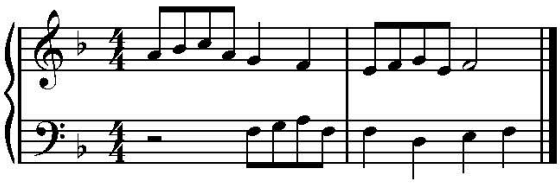

B. _____

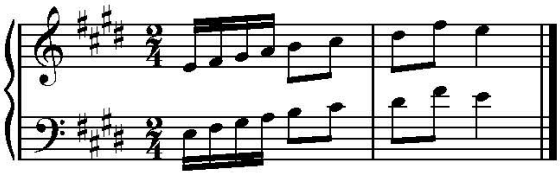

C. _____

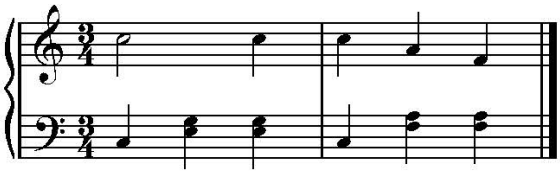

D. _____

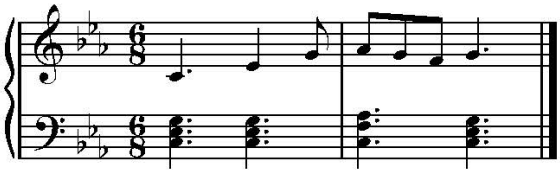

E. _____

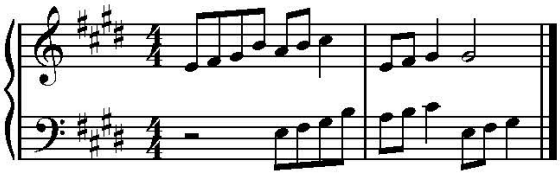

F. _____

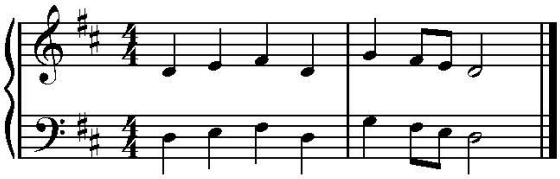

Practice tests only-not for offical use

EAR TRAINING

14. You will hear five triads played in broken and blocked form. These triads will be in root position and either Major, minor, Augmented or diminished. Identify each as **MAJ, min, AUG, or dim.** 5

1. _____ 2. _____ 3. _____ 4. _____ 5. _____

15.

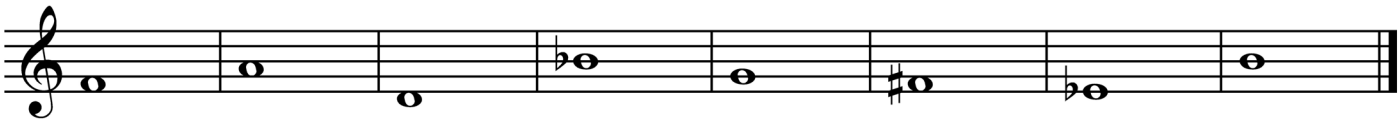

You will hear eight intervals above or below the given note. All intervals are within one octave and will be **Major, minor or Perfect.** The given notes are for reference only. Classify each interval as to **type and size.** 4

Type: 1. _____ 2. _____ 3. _____ 4. _____ 5. _____ 6. _____ 7. _____ 8. _____

Size: 1. _____ 2. _____ 3. _____ 4. _____ 5. _____ 6. _____ 7. _____ 8. _____

16.

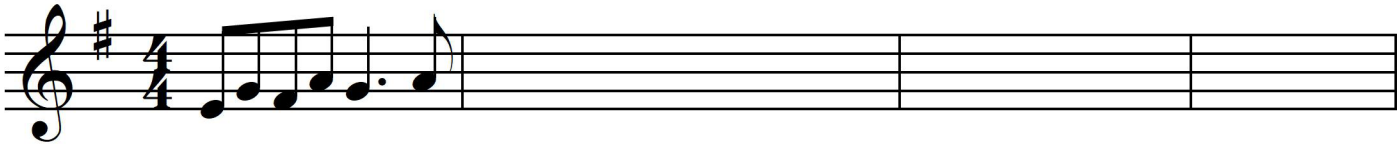

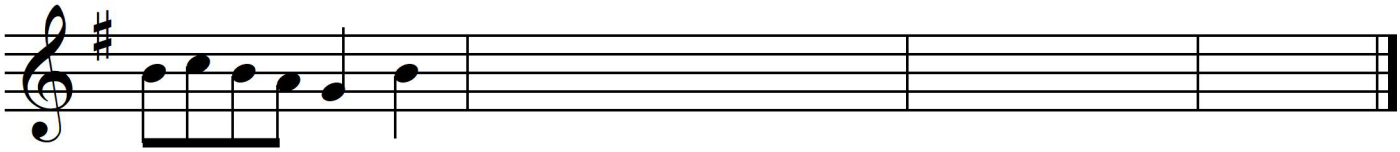

You will hear eight measures of melodic dictation in **e melodic minor.** Fill in the blank measures. 6

BONUS QUESTION

+ 1/2 or + 1 point only 1

Choice of one of the following:

A. **Sight Singing** eight measures in a **melodic minor** key, or
B. **Rhythmic Sight Reading** eight measures

SCORE: _____ (1 pt for 90 – 100% OR ½ pt for 50 – 89%) Administered by: _____

(Use red ink.)

Practice tests only-not for offical use

COPYRIGHT 2018 TMTA/TMTEF

TMTA★SA
Texas Music Teachers Association
★Student Affiliate★

Whitlock Level
Spring 2019 **12**

Theory Test Ear Training Instructions

For each question:

A. Play according to suggested tempo.
B. All examples are MM ♩: = 60
C. Leave plenty of silence between repetitions to allow hearing mentally.
D. Pause the audio tracks as needed to allow students time to write their answers.

Question 14: Triad Identification

1. Read the test question aloud and answer any questions.
2.

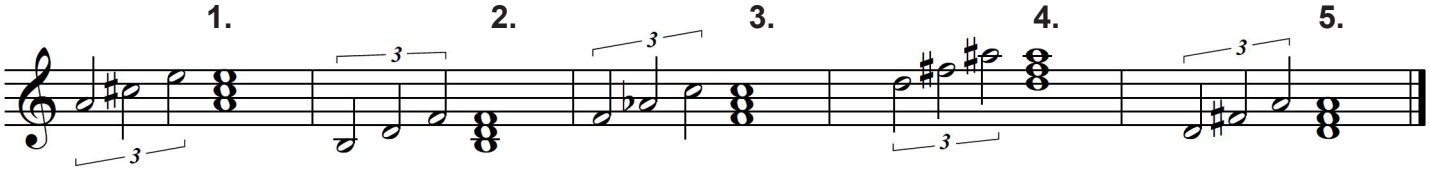

Play the first triad using the method illustrated in measure one. Pause. Repeat.
3. Continue similarly through all examples.
4. Play all examples once more, pausing briefly between each example.

Question 15: Intervals

1. Read the test question aloud and answer any questions.
2. Explain that the student does not need to write the second note. The beginning notes are given for reference.
3.

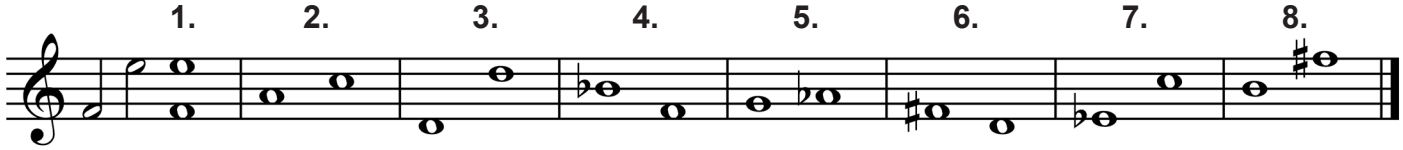

Play the first test example using the method illustrated in measure one. Pause. Repeat.
4. Continue through all examples, playing each interval broken and blocked.
5. Play all examples once more, broken and blocked, pausing briefly between each example.

Question 16: Melodic Dictation

1. Read the test question aloud and answer any questions.
2. Explain that you will play an eight-measure melody. Measures one and five are given.
3. Play the scale and tonic triad tones 1-3-5-3-1. Repeat the keynote and say its letter name.
4. Establish the tempo and beat by tapping and counting aloud one measure before each time you play. Do not count or tap while playing.
5. Play all eight measures.
6. Repeat measures one through four. Tell the students they may sing this time as you repeat measures one through four a second time.
7. Play measures one and two. Pause. Repeat.
8. Play measures three and four – preceded by the last note of measure two. Pause. Repeat.
9. Play measures one through four once more. Pause.
10. Repeat steps 6-9 for measures five through eight. Pause. Play all eight measures once more.

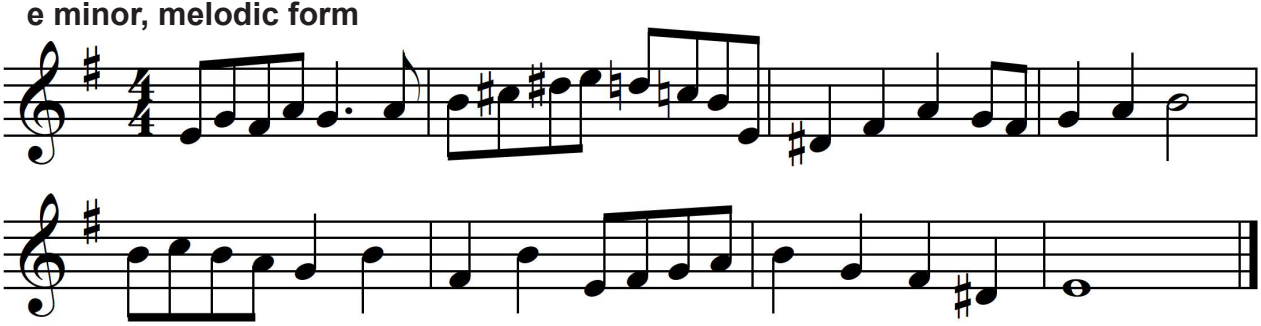

e minor, melodic form

Continued on the back

Practice tests only-not for offical use

BONUS – For either Sight Singing or Rhythmic Sight Reading

- This question is to be given individually to students.
- Each student should have several minutes to look over the example.
- The student may set the tempo, but must keep a steady beat.
- Students are to use the separate sheet enclosed.
- Each student may have two tries. After the first try, indicate the location and type of error made.
- In grading, if 90% or more is correct, award 1 point. If 50% to 89% is correct, award ½ point.
- Teachers, indicate +1/2 or +1 point only for bonus.
- Record the score on the student's paper in red ink.

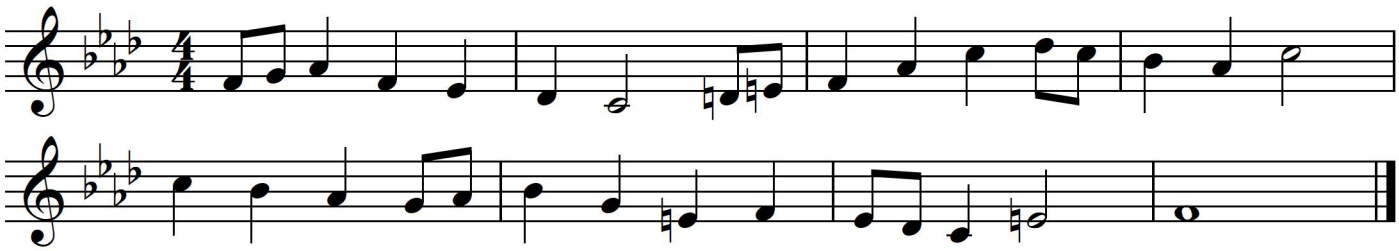

A. Sight Singing

1. Explain that the student may use syllable names, letters, numbers, or neutral syllables in singing.
2. If the student wishes to transpose to a more comfortable key, this is permissible.
3. Play the scale, ascending and descending. Play the tonic triad and the tonic triad tones 1-3-5-3-1.
4. Repeat and identify the keynote. Suggestion: The student may sing more comfortably if the teacher will sing the scale and triad prior to the administration of the test question.

f minor, melodic form

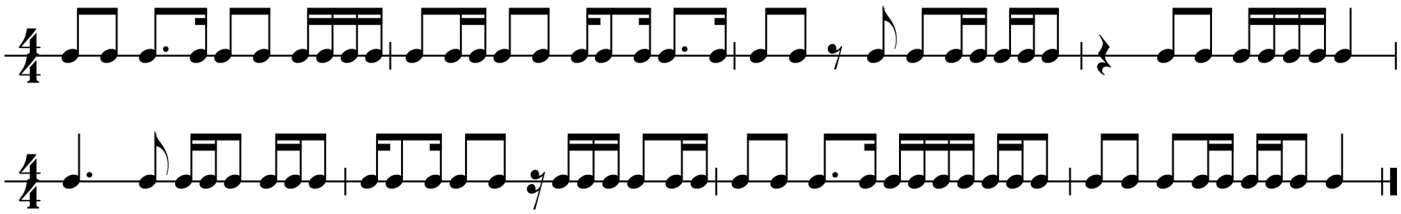

B. Rhythmic Sightreading

Explain that students may tap, clap, say, or play the notes.

Practice tests only-not for offical use

COPYRIGHT 2018 TMTA/TMTEF

TMTA★SA
Texas Music Teachers Association
★Student Affiliate★

Sight Singing and Rhythmic Sight Reading
Student's Example

Choose one of the following two options.

SIGHT SINGING

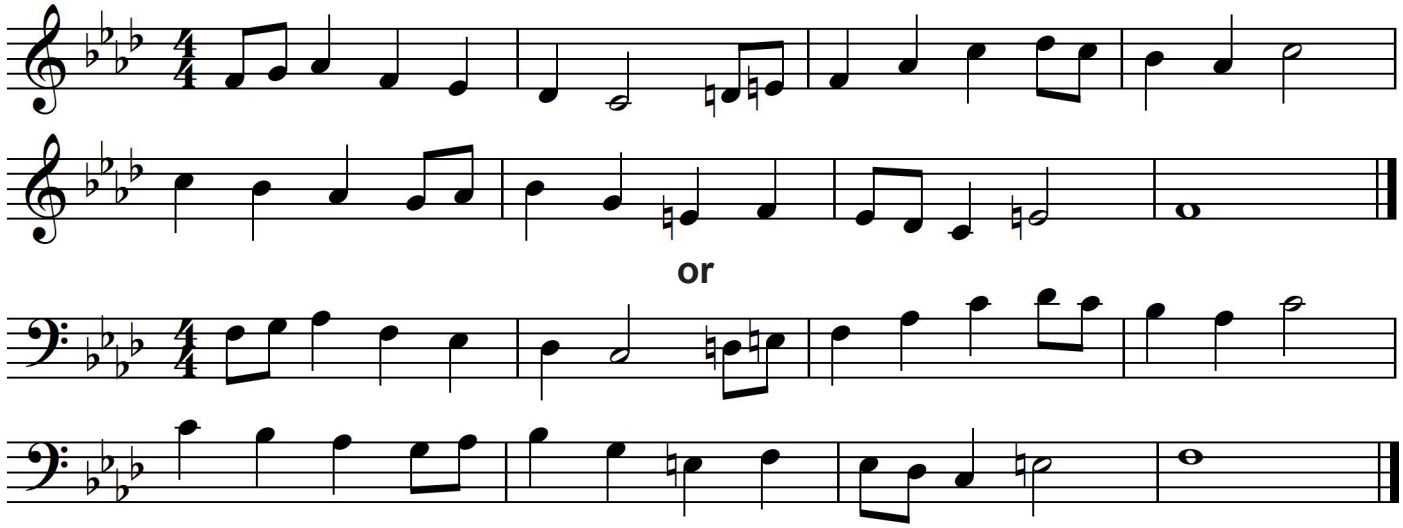

Take a few moments to look over the sight singing bonus question below.

- You may use syllable names, letters, numbers, or neutral syllables in singing.
- You may set your own tempo, but keep a steady beat.
- You may have two tries.
- You may transpose this example higher or lower, if necessary for your vocal range.
- The teacher will play or sing the scale and tonic triad for you.
- After the first try, the teacher will indicate the location and type of any error(s) made.

Please tell the teacher when you are ready to begin.

f minor, melodic form

RHYTHMIC SIGHT READING

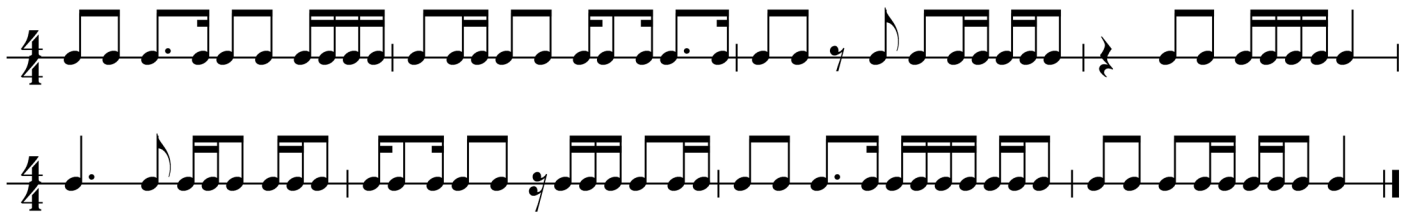

Take a few moments to look over the rhythmic sight reading bonus question below.

- You may tap, clap, say, or play the notes.
- You may set your own tempo, but keep a steady beat.
- You may have two tries.
- After the first try, the teacher will indicate the location and type of any error(s) made.

Please tell the teacher when you are ready to begin.